Trades Learning Centre

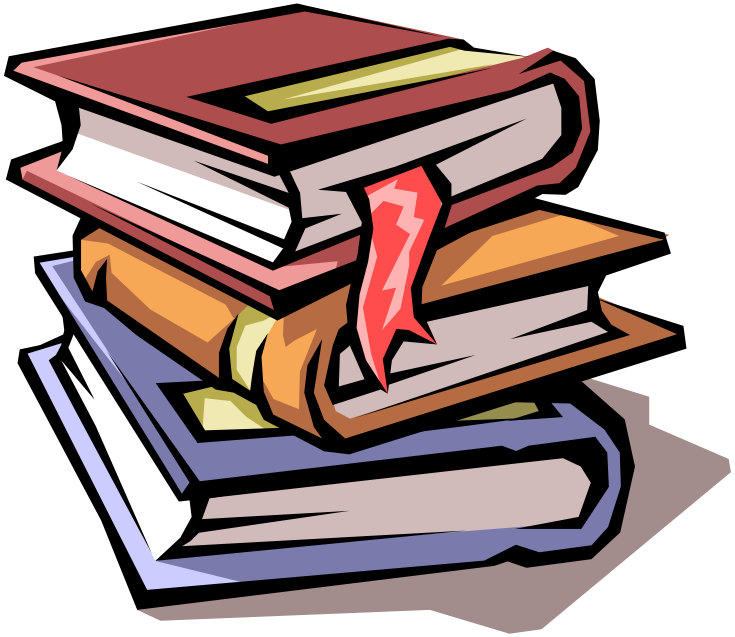

Sample Abstract Reasoning Test

ABSTRACT REASONING

DIRECTIONS:

Each problem has four Problem Figures and five Answer Figures. The four Problem Figures form a series with something happening in each Problem Figure. You are to choose the Answer Figure that should be the next figure (or the fifth one) in the series. Then mark you answer on your answer sheet.

1.

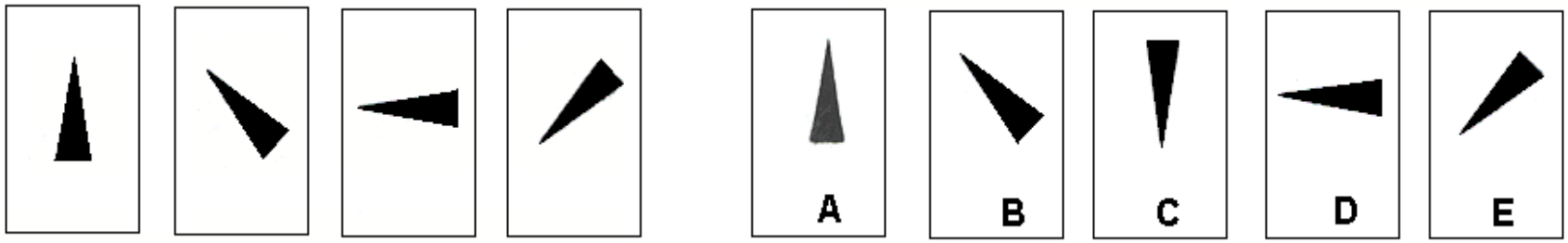

2.

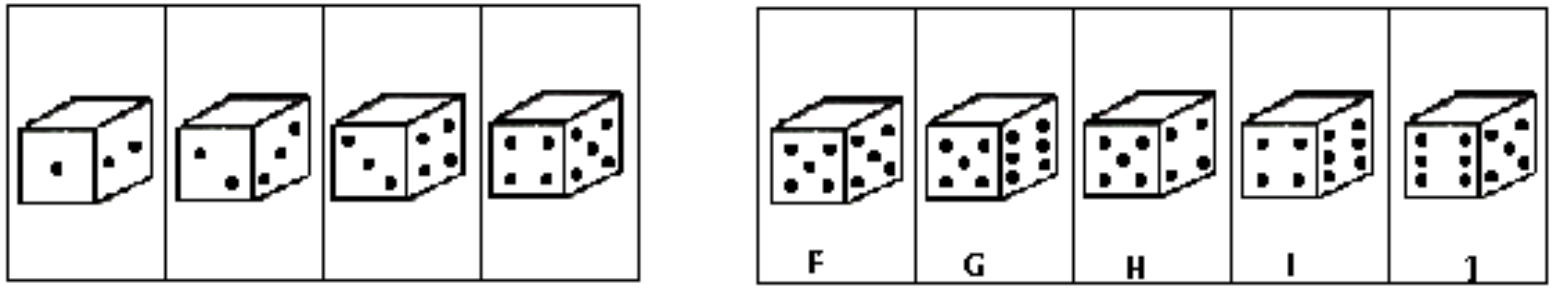